3. Sınıf Matematik Geometrik Cisimlerin Yüzleri ve Yüzeyleri Testi Çöz

1)

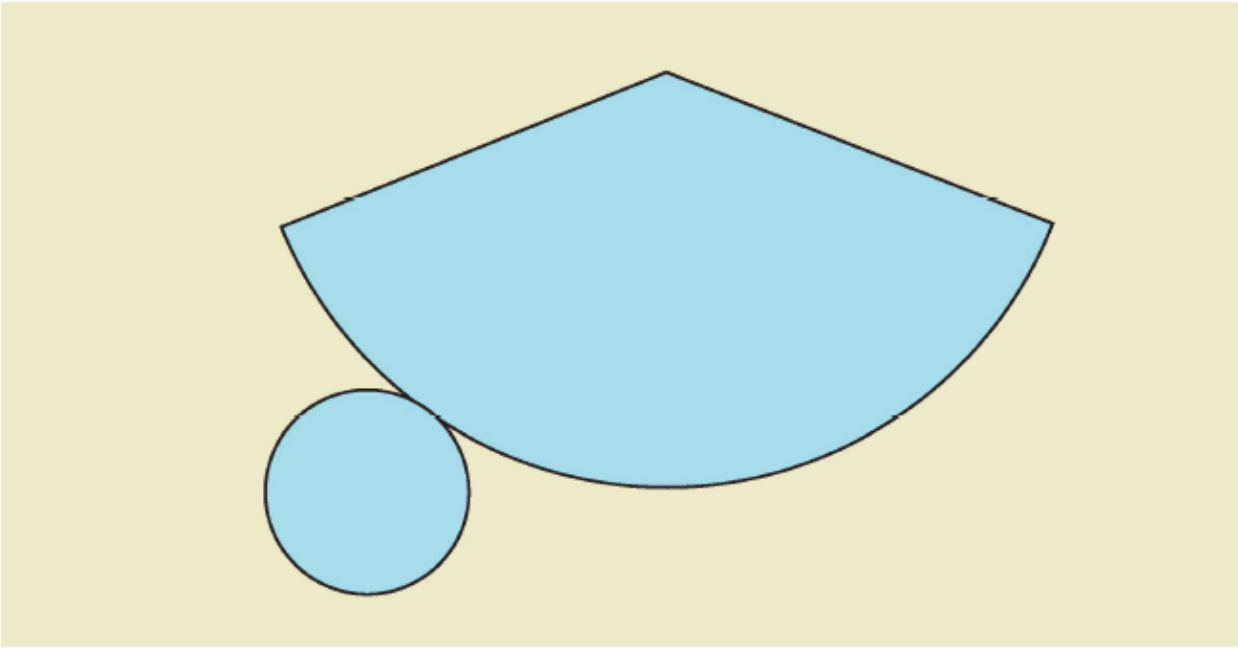

Açınımı yukarıdaki gibi olan cisim aşağıdakilerden hangisidir?

A)

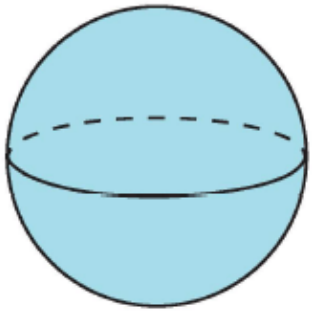

B)

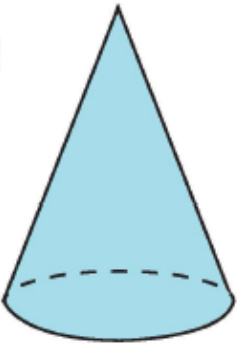

C)

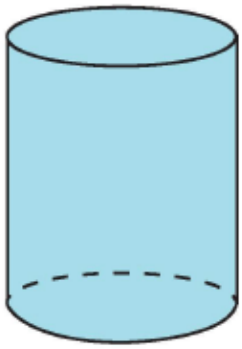

Cevap : B

2)

Aşağıdaki düzlemsel şekilden hangisi, yukarıdaki cismin yüzeylerinden biridir?

A)

B)

C)

Cevap : C

3)

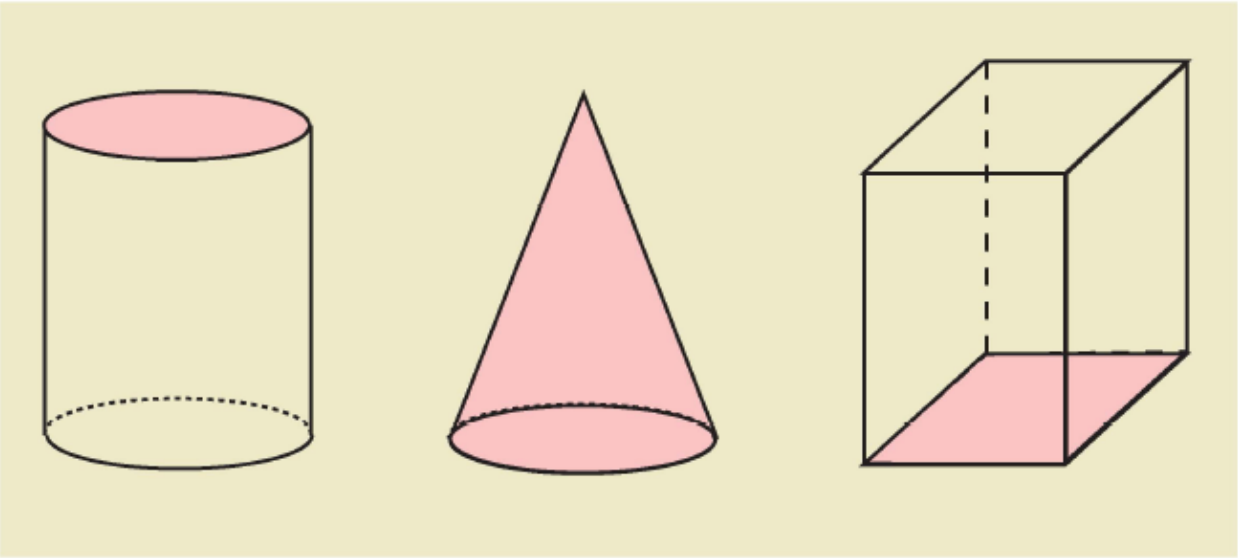

Yukarıda verilen cisimlerden kaç tanesinin yüzü boyalıdır?

A) 1 B) 2 C) 3

Cevap : C

4) Yüzü ve yüzeyi aynı olan cisim aşağıdakilerden hangisidir?

A) Küre B) Koni

C) Silindir

Cevap : A

5)

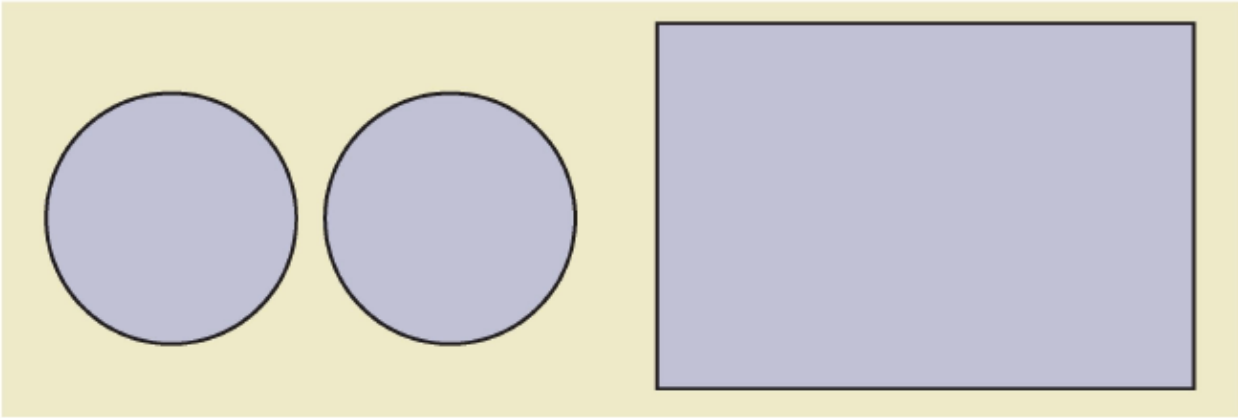

Yukarıda verilen düzlemsel şekil-
ler hangi cismin yüzeyleridir?

A) Koni

B) Küre

C) Silindir

Cevap : C

6)

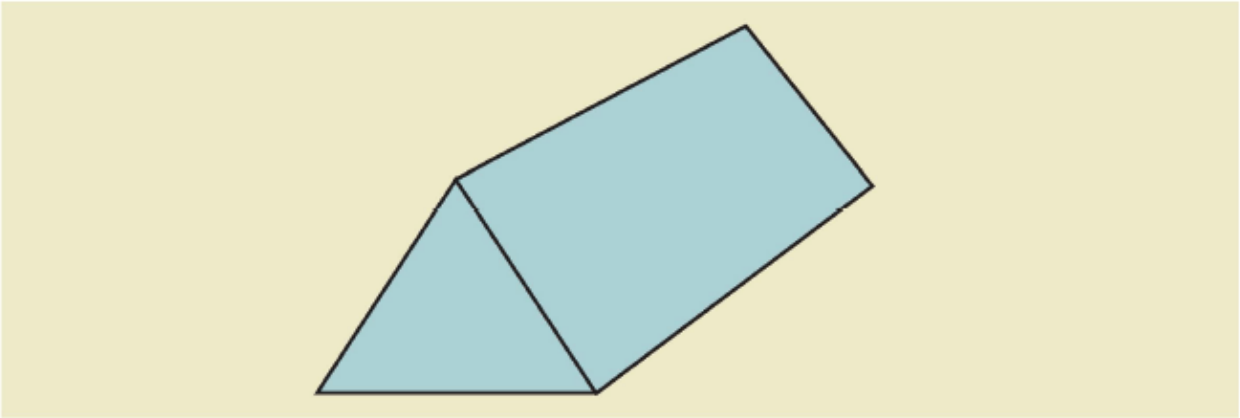

Yukarıdaki cismin yüzleri kullanılarak hangi düzlemsel şekil çizilemez?

A) Üçgen
B) Dikdörtgen
C) Kare

Cevap : C

7)

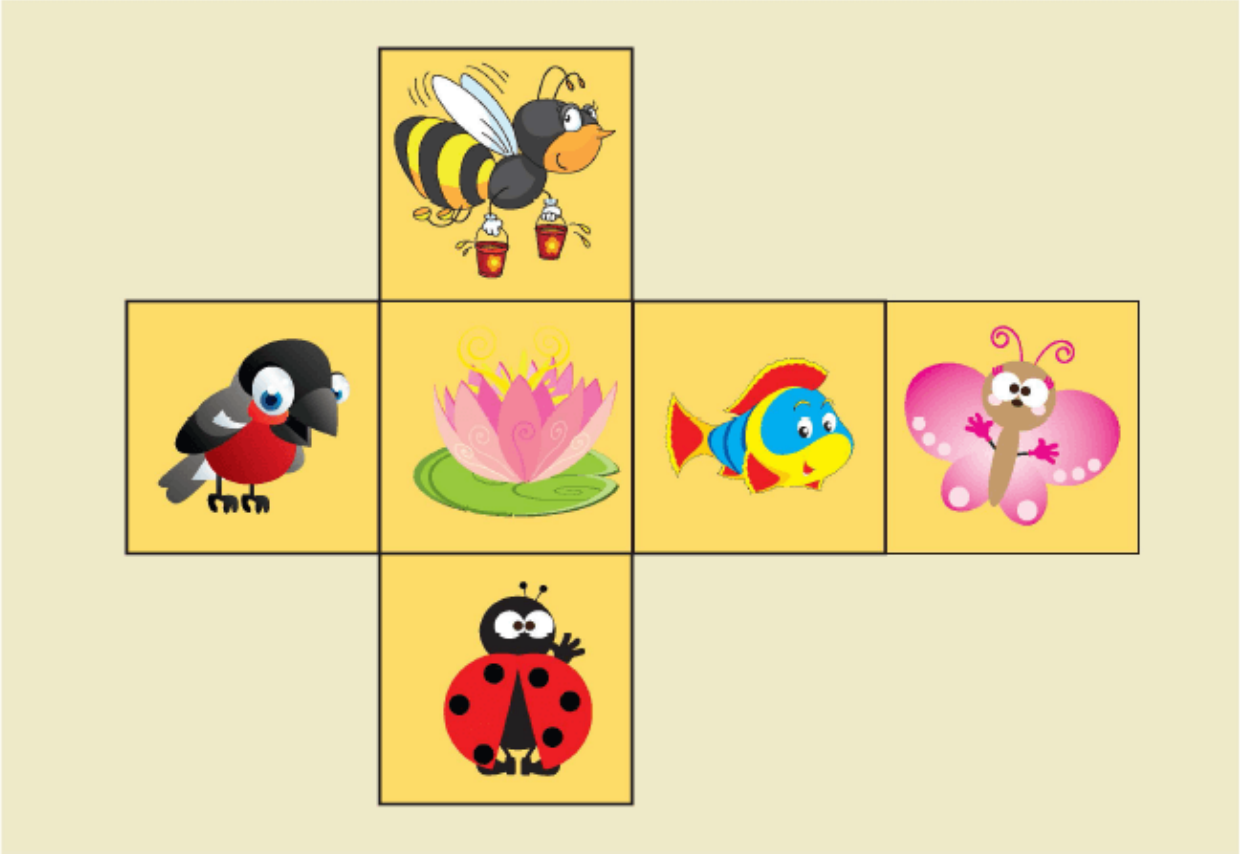

Yukarıda açınımı verilen küpte kelebeğin karşısındaki yüze hangisi gelir?

A) 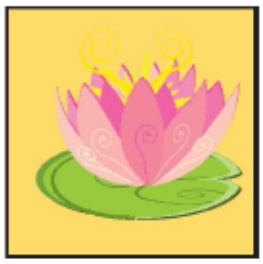

B) 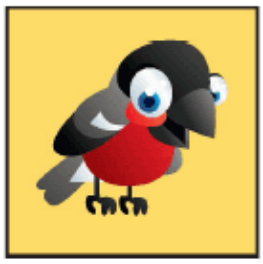

C) 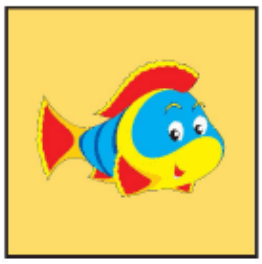

Cevap : A

[Online Test Çöz]

[Pdf İndir]